Area Day 1

Comparing areas

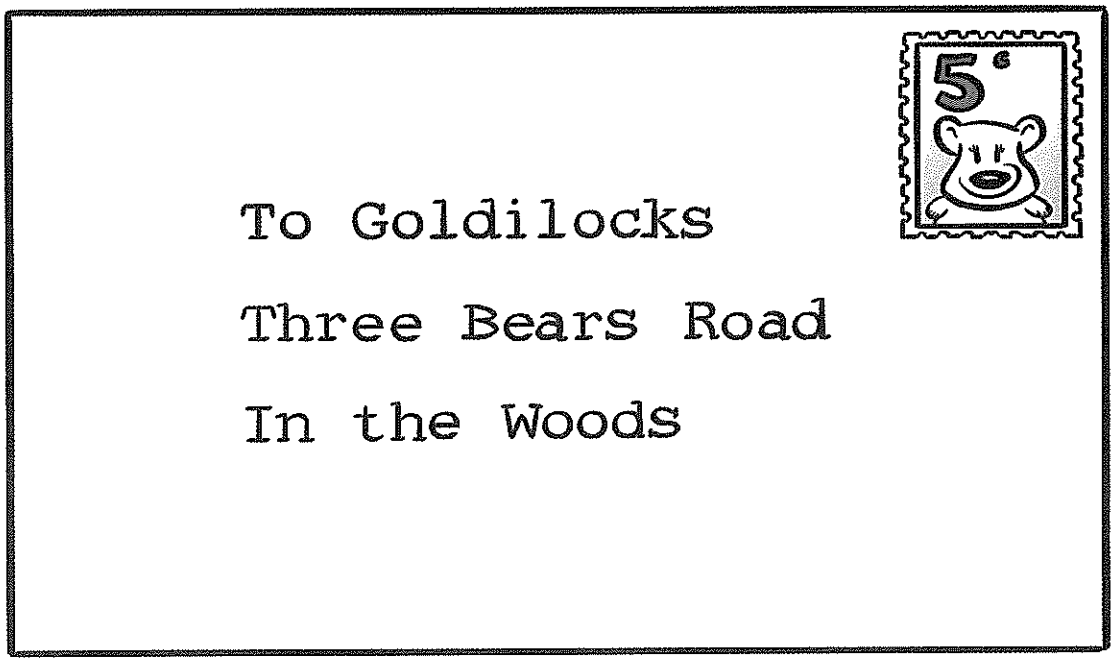

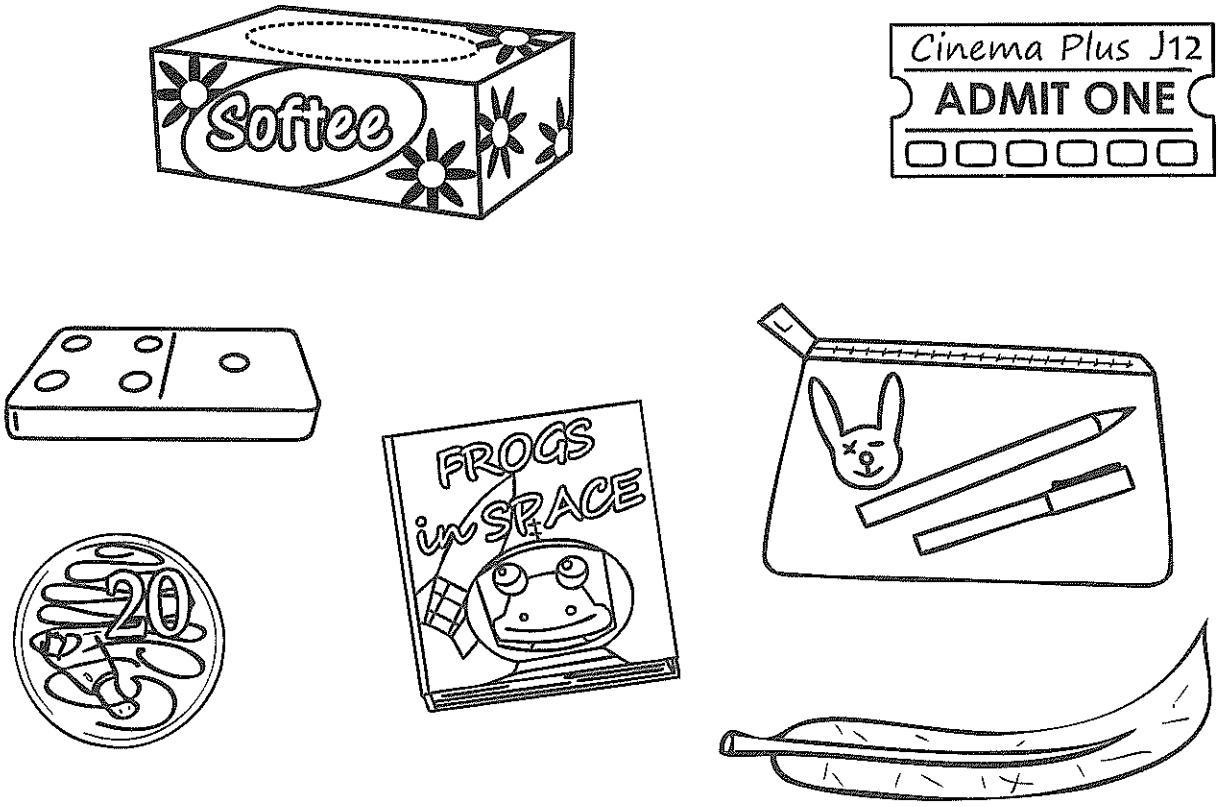

Colour all the things that would be smaller than the envelope if they were placed on top of it.

Area Day 1 Direct comparison of area

Sue put the red book on top of the green book.

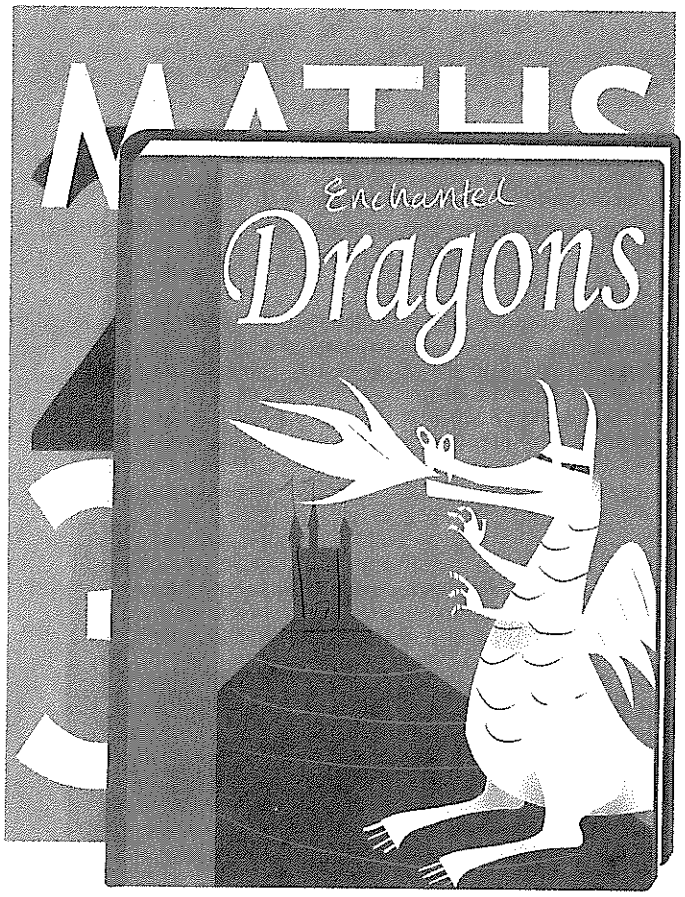

I can compare areas.

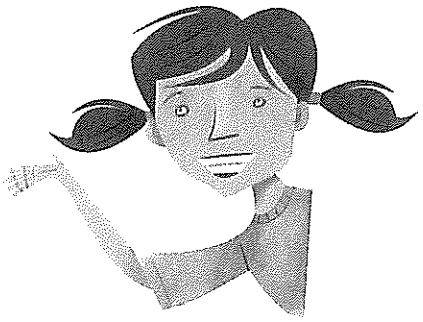

Which book has the larger area? _____

Pick a book then compare it to the area of other books by covering one with the other.

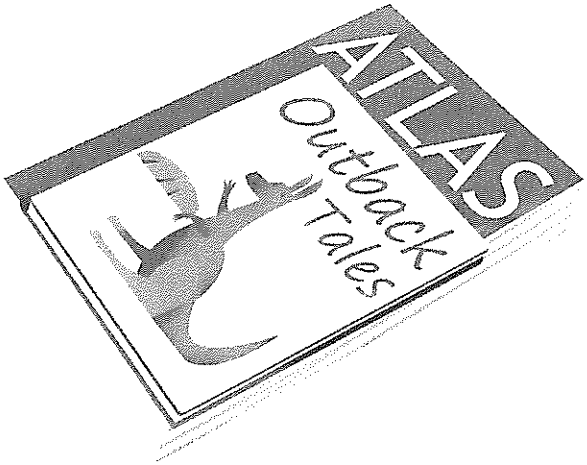

The atlas is larger.

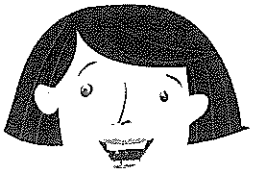

Area Day 2

Covering areas

UNIT 22

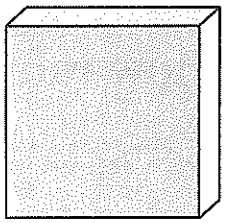

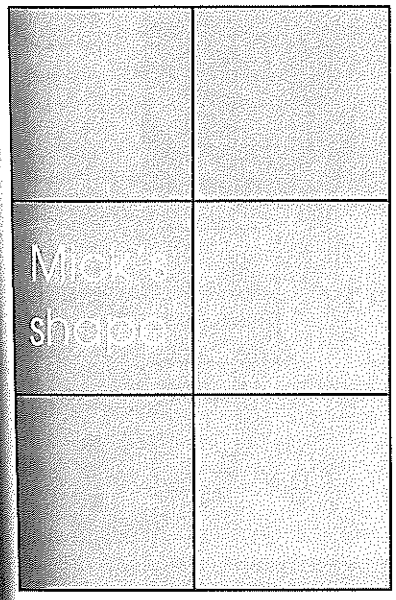

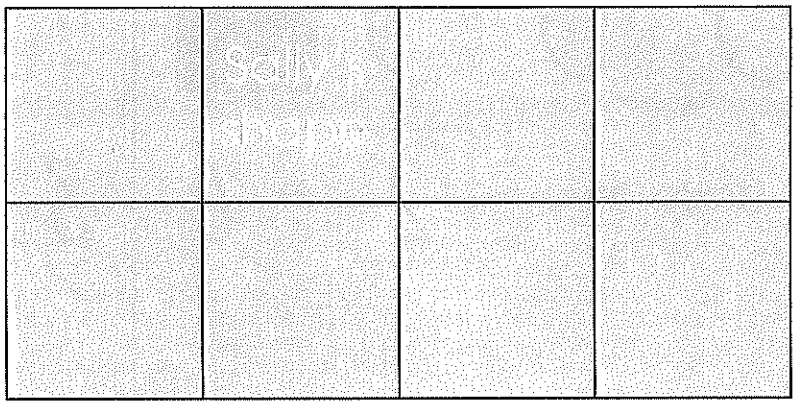

Mick and Sally made a shape each.
They covered the areas of their shapes with square blocks.

Who had the larger shape? _____

Discuss with a friend how you knew it was larger.

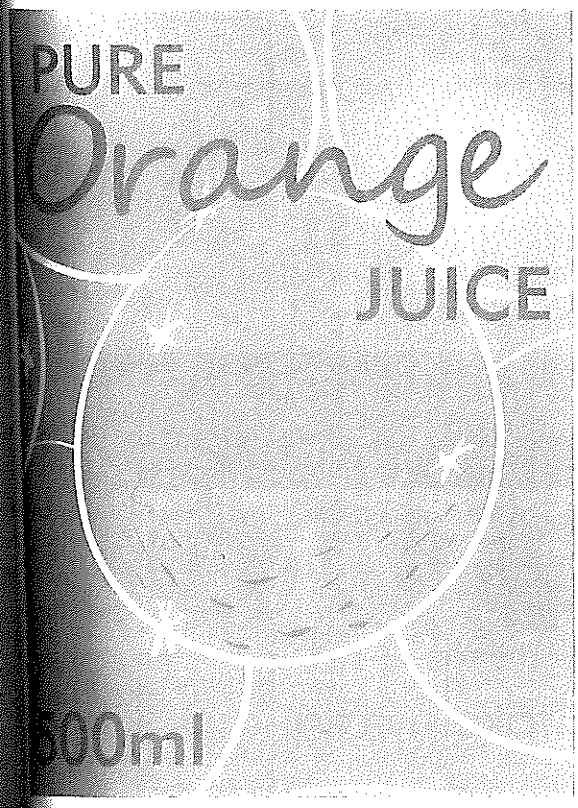

Cover the area of the juice carton with square blocks.
How many square blocks did you use?

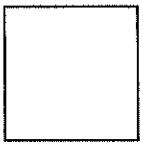

Don't leave any gaps.

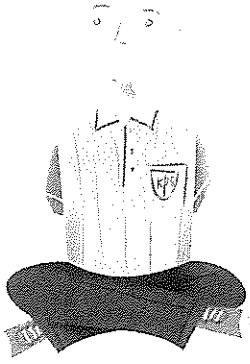

Name _____

Class _____ Date _____

Area Day 2

MES1.2 ▸ Describes area using everyday language and compaes areas using direct comparison

1 Colour the shape that has the largest area.

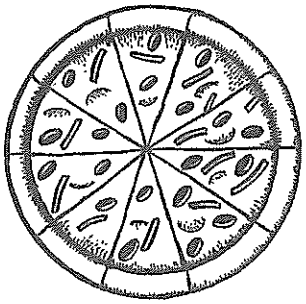

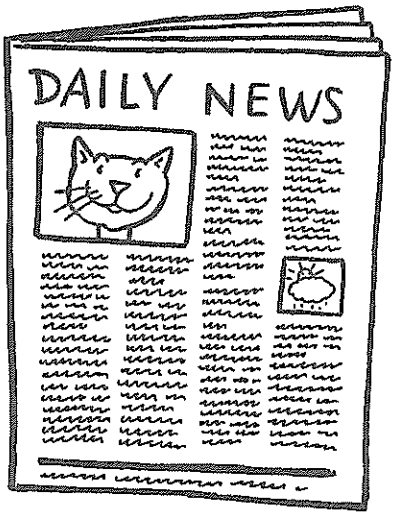

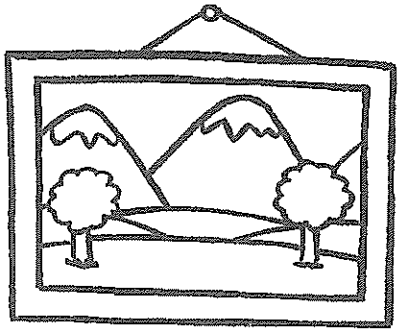

2 Sally covered two books with patterns blocks. Circle the largest book.

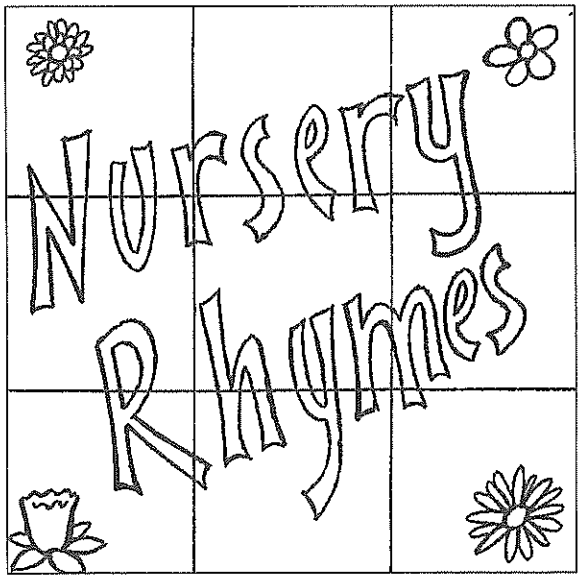

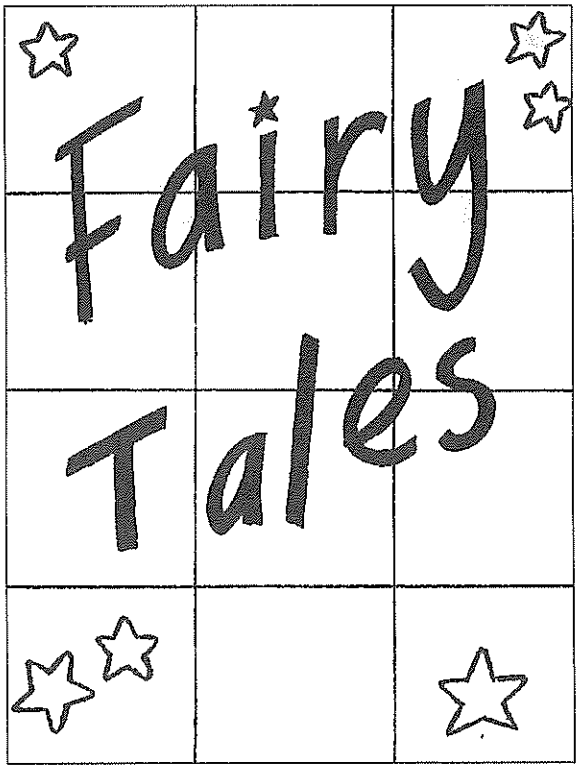

New Maths Plus Assessment and Work Sample Blackline Masters K, Early Stage 1 © Horwitz Education 2003